Shading Shapes

I can shade $\frac{1}{2}$, $\frac{1}{4}$ or $\frac{2}{4}$ of a shape.

1.

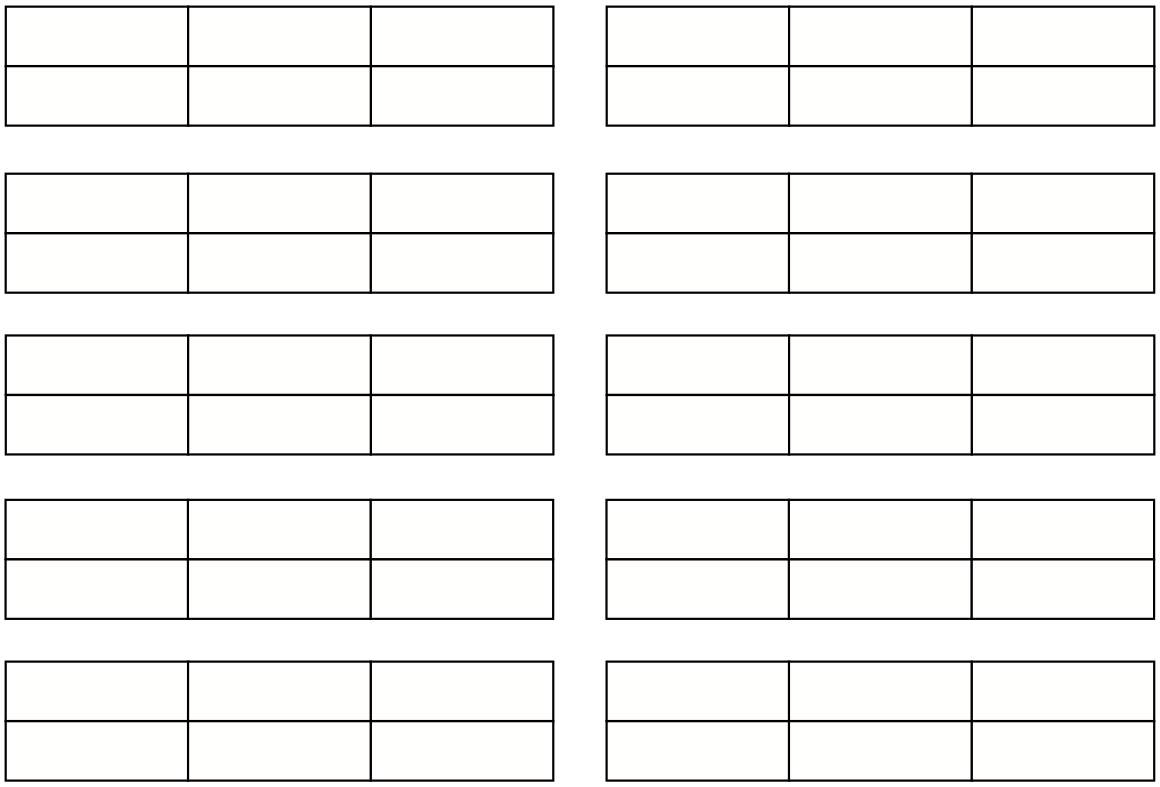

Can you find 10 different ways to shade $\frac{1}{2}$ of these shapes?

2.

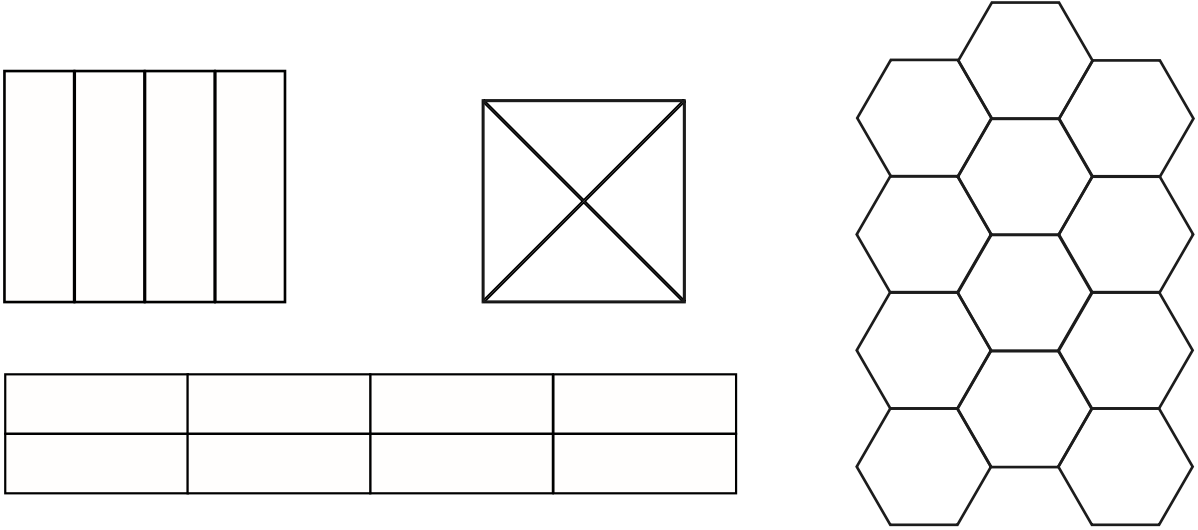

Shade $\frac{1}{4}$ of these shapes.

Shading Shapes

3.

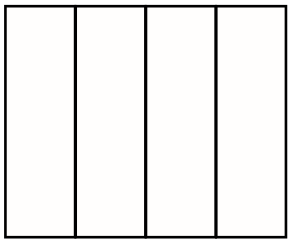

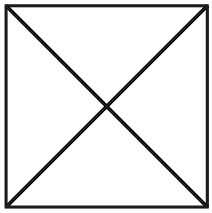

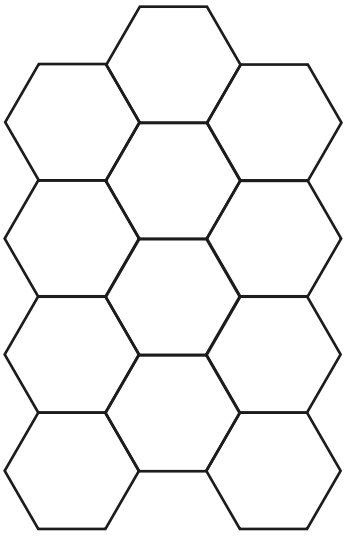

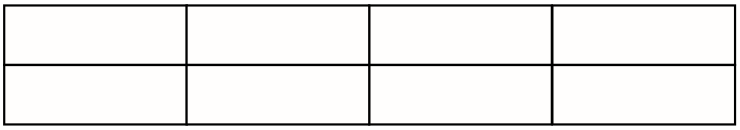

Shade $\frac{2}{4}$ of these shapes.

4.

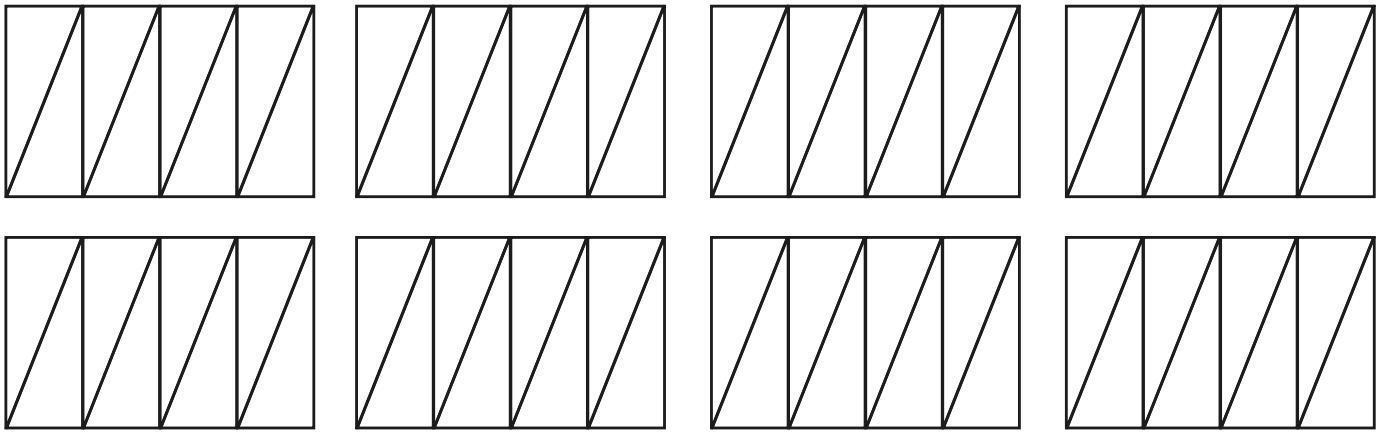

Find 8 different ways to colour $\frac{1}{4}$ of this shape.

5. How would you explain $\frac{1}{2}$ to someone?

How would you explain $\frac{1}{4}$ to someone?

How would you explain $\frac{2}{4}$ to someone?